Find the equation of each line in point slope form and then convert to slope intercept form.

**1.**

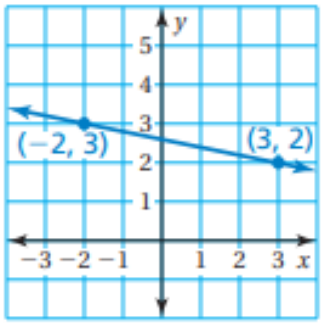


**2.**

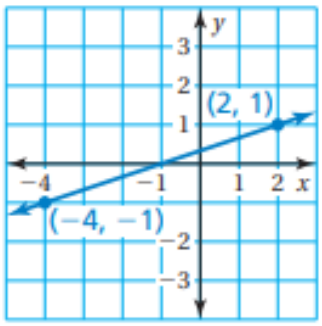


**3.**

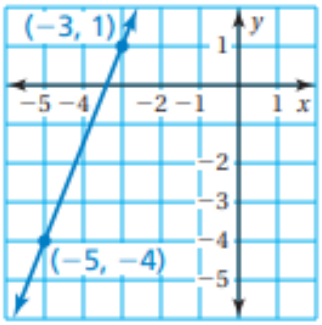


**7.**

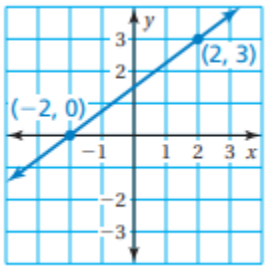


**8.**

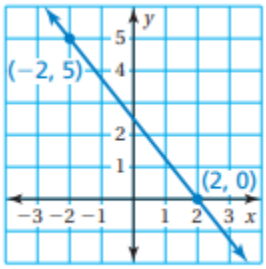


**9.**

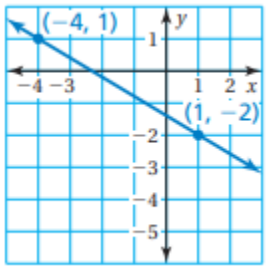


**10.**

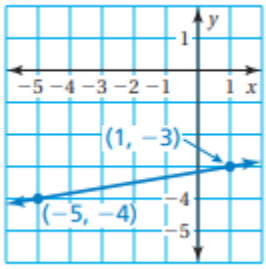


**11.**

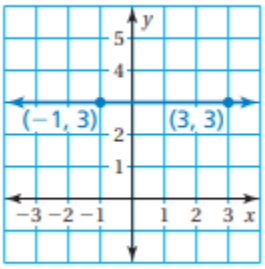


**12.**

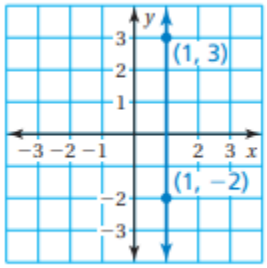